paxel123.com – Anna Margrét Ólafsdóttir

Lita og telja form

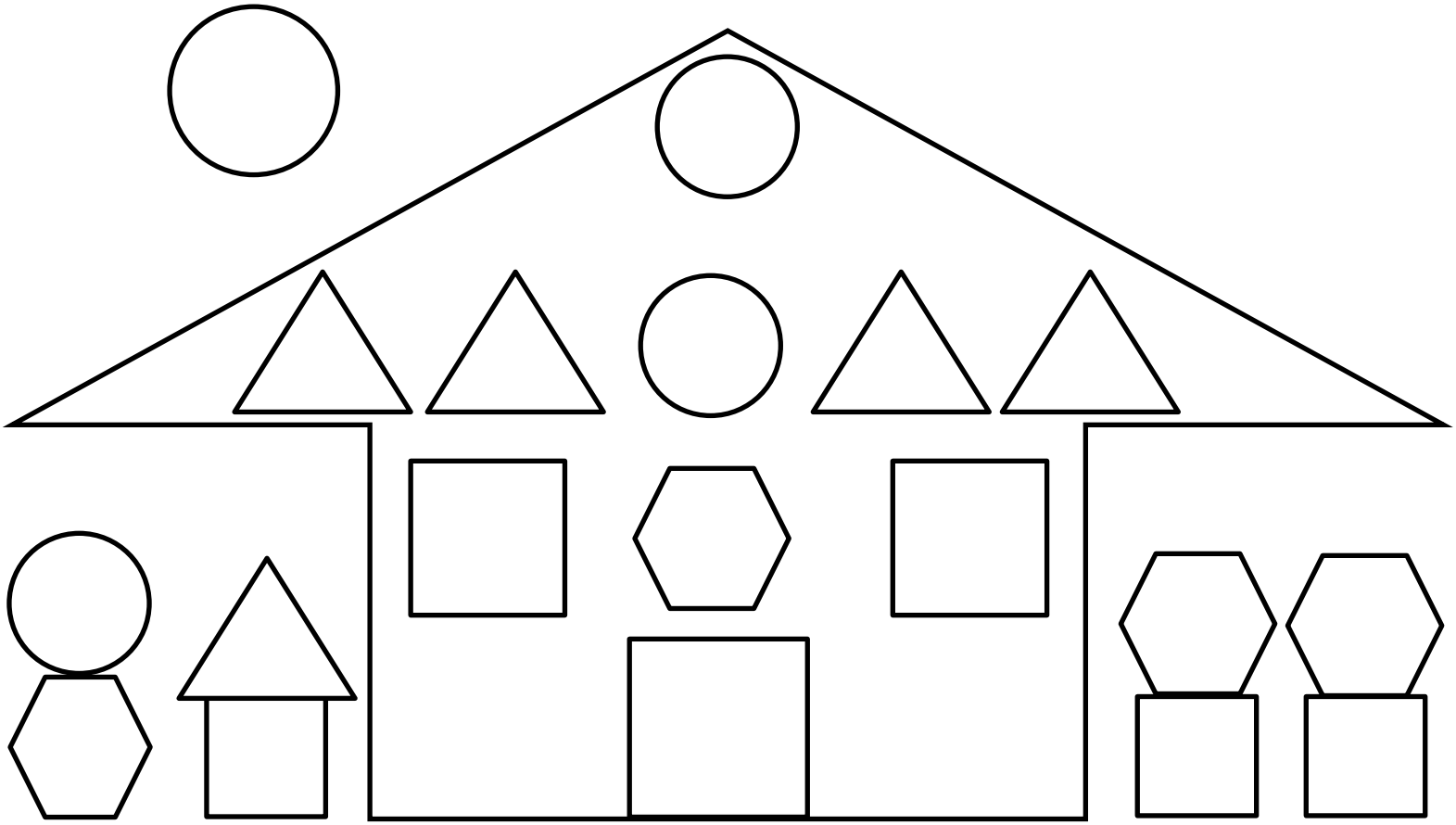

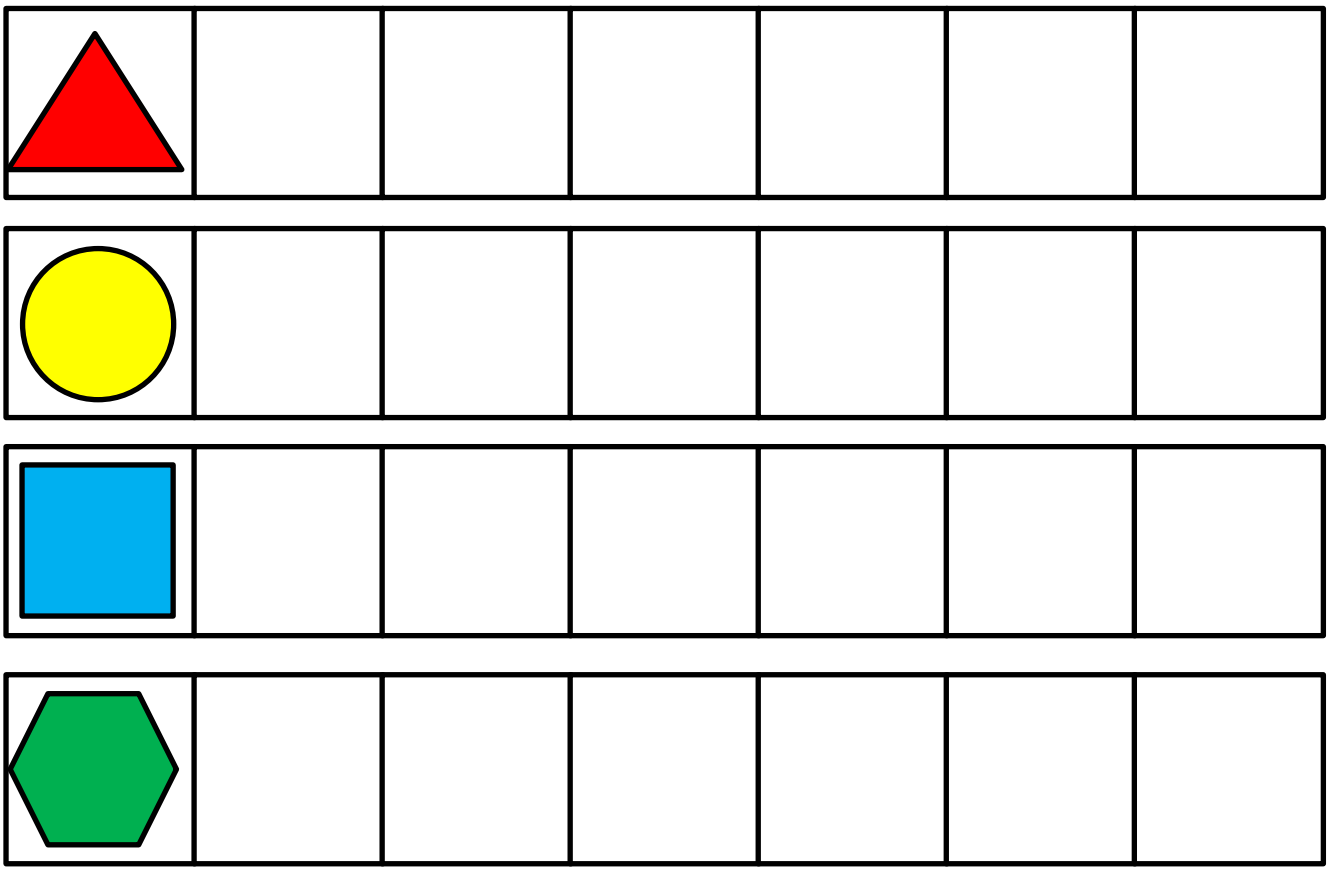

Litaðu formin í sama lit og þau eru neðst á blaðsíðunni. Teldu svo hvert form fyrir sig og teiknaðu svo í reitina hér fyrir neðan. Hvað eru margir rauðir ferningar eða grænir þríhyrningar? Af hverju er mest – minnst – jafnt?